Name: _____

Period:_____

HW—12:2— Wave Reactions
Mr. Murray, IPC
www.aisd.net/smurray

Assigned: Thurs., 4/21/04
Due: Tues., 5/4/04

When a wave hits a hard boundary it: _____

When a wave reaches a corner it:_____

When a wave hits a soft boundary it: _____

When a wave hits a clear boundary it: _____

Give an example of reflection: (Be sure to tell what wave is being reflected and off of what)

Give an example of absorption:

Question on back

Name: _____

Period:_____

HW—12:2— Wave Reactions
Mr. Murray, IPC
www.aisd.net/smurray

Assigned: Thurs., 4/21/04
Due: Tues., 5/4/04

When a wave hits a hard boundary it: _____

When a wave reaches a corner it:_____

When a wave hits a soft boundary it: _____

When a wave hits a clear boundary it: _____

Give an example of reflection: (Be sure to tell what wave is being reflected and off of what)

Give an example of absorption:

Question on back

Name: _____

Period:_____

HW—12:2— Wave Reactions
Mr. Murray, IPC
www.aisd.net/smurray

Assigned: Thurs., 4/21/04
Due: Tues., 5/4/04

When a wave hits a hard boundary it: _____

When a wave reaches a corner it:_____

When a wave hits a soft boundary it: _____

When a wave hits a clear boundary it: _____

Give an example of reflection: (Be sure to tell what wave is being reflected and off of what)

Give an example of absorption:

Question on back

HW 12:2

When harmonic motion eventually dies out we call this:

When two waves help each other get bigger we say that they are using what kind of interference?

When two waves cancel each other out we call this?

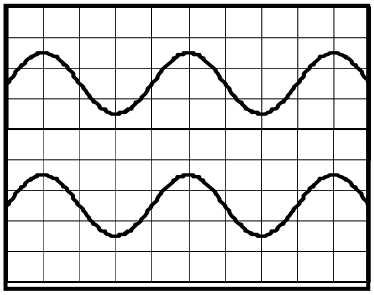

Are these waves in-phase or out-of-phase?

Will these waves form a combined wave that is bigger or smaller in amplitude?

HW 12:2

When harmonic motion eventually dies out we call this:

When two waves help each other get bigger we say that they are using what kind of interference?

When two waves cancel each other out we call this?

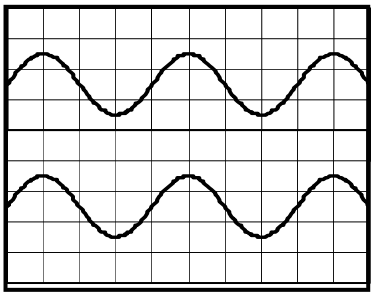

Are these waves in-phase or out-of-phase?

Will these waves form a combined wave that is bigger or smaller in amplitude?

HW 12:2

When harmonic motion eventually dies out we call this:

When two waves help each other get bigger we say that they are using what kind of interference?

When two waves cancel each other out we call this?

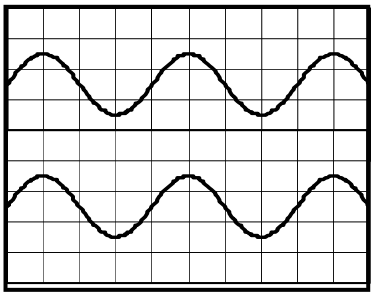

Are these waves in-phase or out-of-phase?

Will these waves form a combined wave that is bigger or smaller in amplitude?